Kakuro Puzzles 1

Adding up to 20

Fill in the blank squares with numbers from 1 to 9, so that the numbers add up to the total required both horizontally and vertically. Each number can only be used once in each row or column. You will need to use both your adding and logic skills!

1.

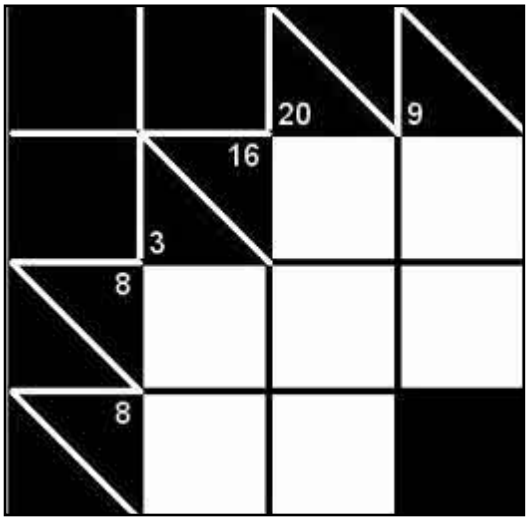

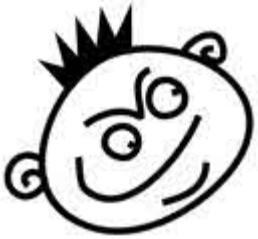

2.

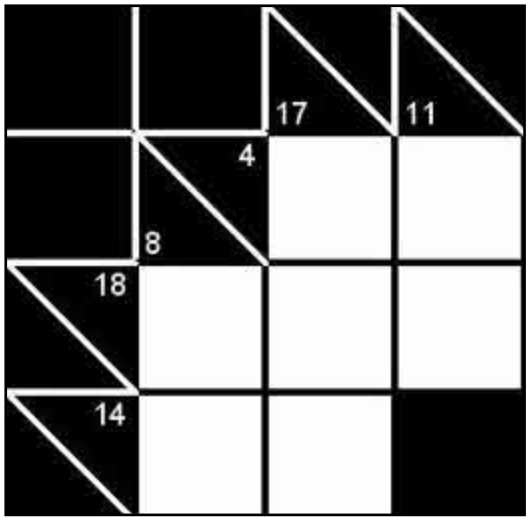

3.

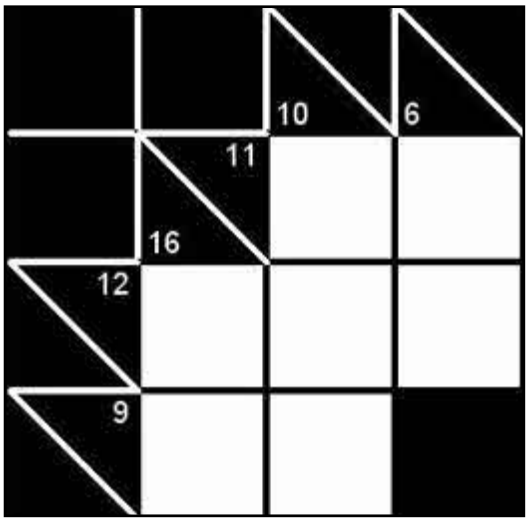

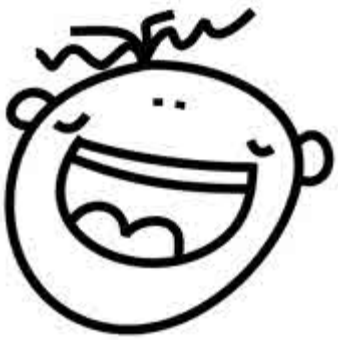

4.

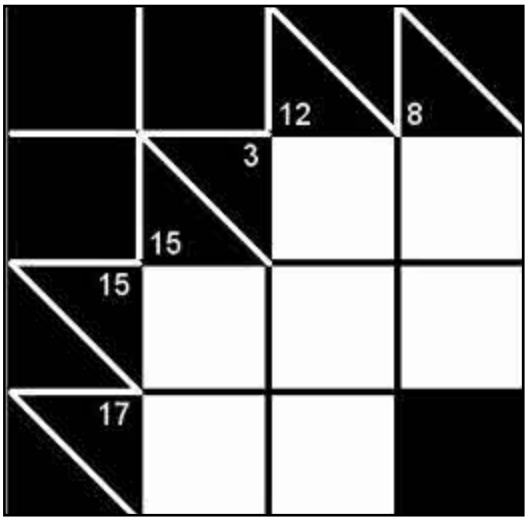